3D Practice Worksheet **Homework #9GO - 7**

Setup the formulas to find the *Surface Area* and *Volume*.		
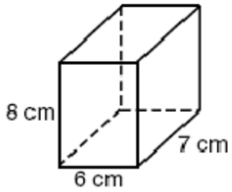	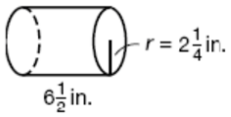	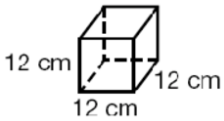
V =	V =	V =
SA =	SA =	SA =

Setup the formulas to find the *Volume*.		
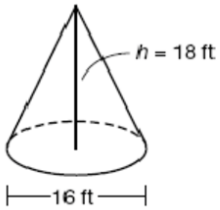	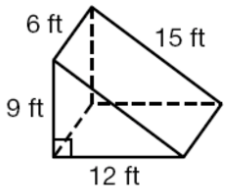	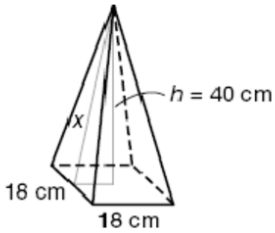
V =	V =	V =

Setup the formulas to find the *Volume and solve*.		
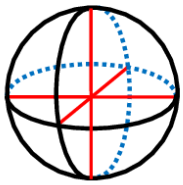 r = 2.2 cm	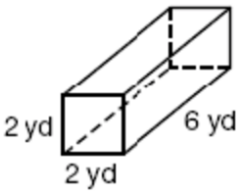	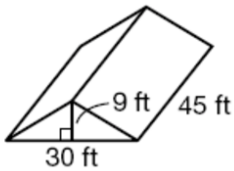
V =	V =	V =
Work	*Work*	*Work*